INDIAN SCHOOL MUSCAT PRIMARY SECTION		
SUBJECT: EVS	Term II	NAME:
TOPIC: Water	Class Test -3	CLASS: II DATE:
RESOURCE PERSON: Ms. EMILDA D'SOUZA		TEACHER'S SIGNATURE:
PARENT'S SIGNATURE :		REMARK:

I. Choose the correct word and fill in the blanks.

wells	rain	germs	dirty	tap	clean	sea

1. Unclean water has _____ in it.
2. We dig _____ to get underground water.
3. _____ is the main source of water.
4. Drinking _____ water is dangerous for our health.

II. Answer the following questions.

1. Name any four sources of water.

_____

_____

III.

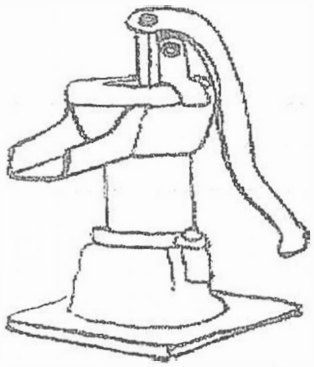

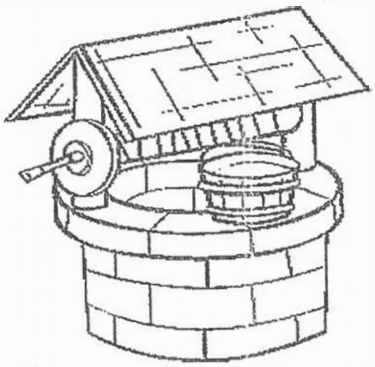

Identify the given picture.

210 copies

IV.

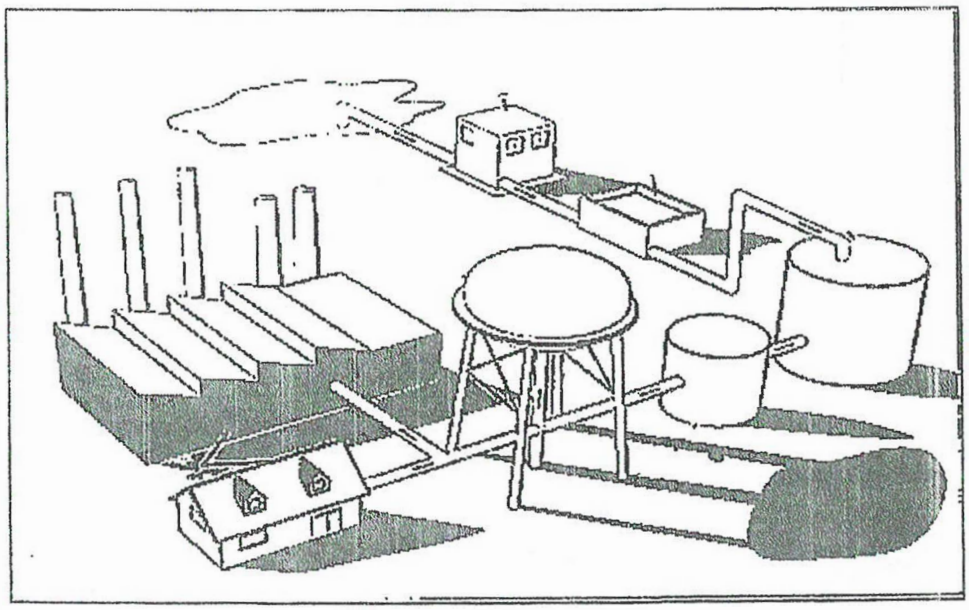

Look at the given picture and answer the following question.

a. Identify the given picture.

_____

b. Why is water taken to the above place ?

_____

_____

V. Think and answer.

1. Will you drink from a glass of water which is kept uncovered overnight? Justify your answer.

_____

_____

VI. Write two ways on how you can save water.

1. _____

2. _____